B-Test S5

Year: 2020-2021

Semester 2

Surname , First Name :

Class : S5MA4ENa

/25

Subject : Mathematics 4 periods

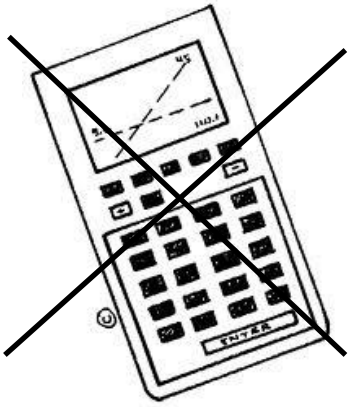

Name of Teacher: Mrs. Duminică

Date : 2 June 2021

Time allowed (in hours / minutes) : 45 minutes

Authorised Materials : Geometric Equipmemt

Instructions or remarks : **NO CALCULATOR.**

Answer the questions in the blank boxes.

SHOW YOUR WORKING AND EXPLAIN YOUR ANSWERS FOR ALL QUESTIONS!

You will be able to insert additional sheets in the copy if you need more space. Please add name and question number to any sheet you add.

1. The S1 and S5 students in our school were asked how many times they visited their grandparents in the last month. The results are shown in the graphs below.

S1 students

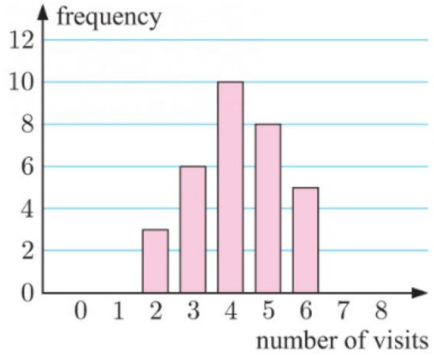

S5 students

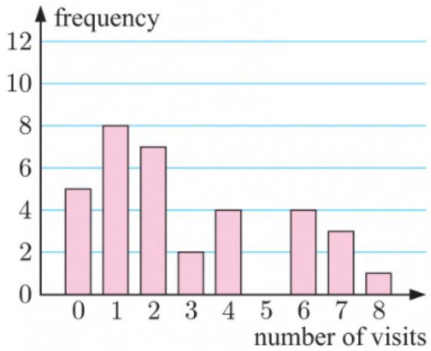

a. For the S5 students, find the: (Show your working) (5 pts)
   i. Median
   ii. Range
   iii. interquartile range
b. Comparing the two graphs, decide which class: (4 pts)
   i. generally visited their grandparents more often (Justify your answer)
   ii. had greater variation in their number of visits? (Justify your answer)

2. In a group of 60 students, 38 play neither football nor tennis, 15 play football, 5 play both football and tennis.
    a. Display the information on a Venn diagram. (3 pts)
    b. Find the number of students playing only tennis. (2 pts)
    c. One student is chosen at random. Given that he/she is playing football, calculate the probability that this student plays tennis also. (3 pts)

3.

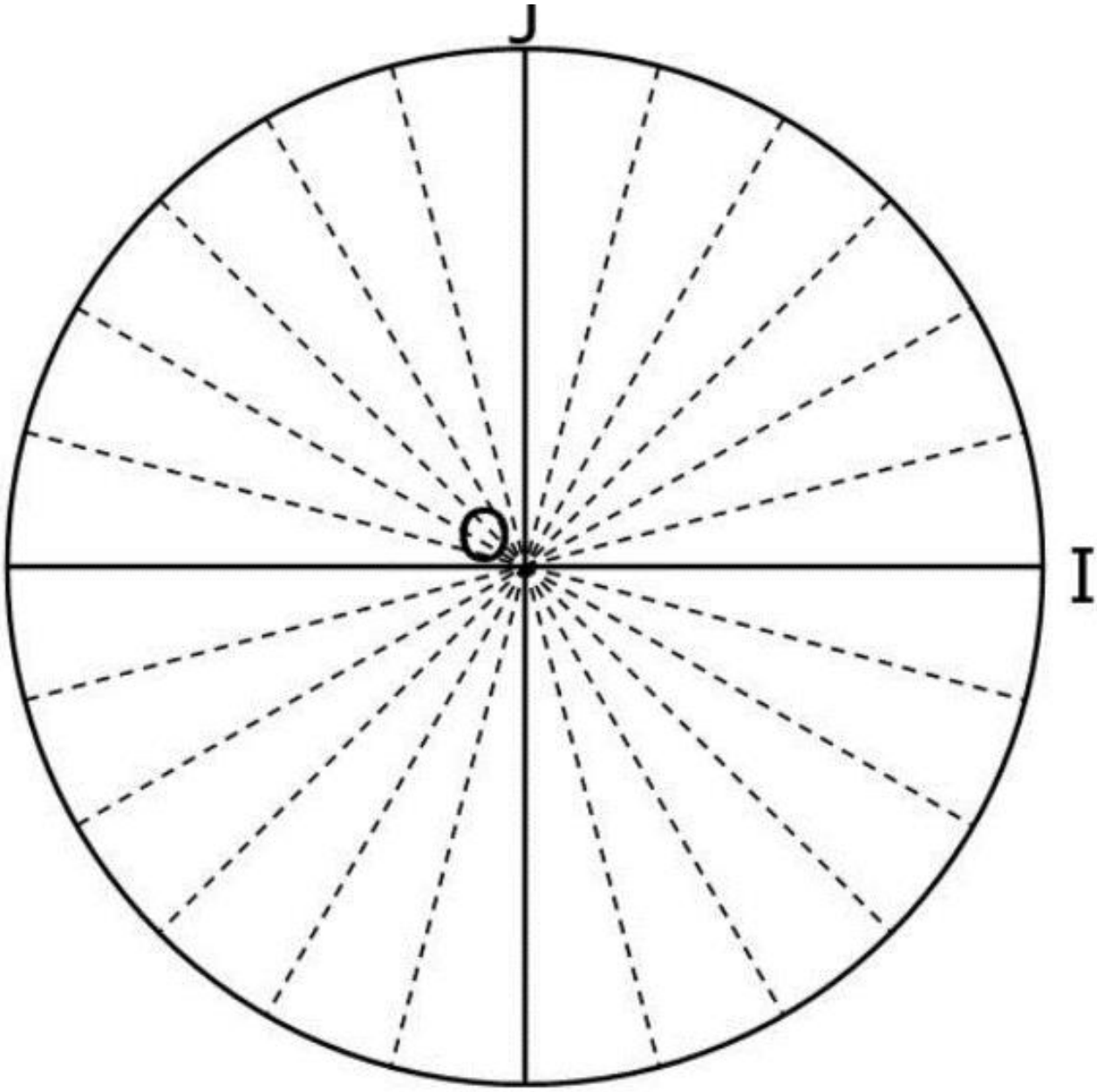

Place on the unit circle the following angles and for each one of them give the sin and the cos: (8 points)

a. $\frac{5\pi}{4}$

b. $\frac{11\pi}{6}$

c. $\frac{\pi}{3}$

d. π

J
O
I